Green activity

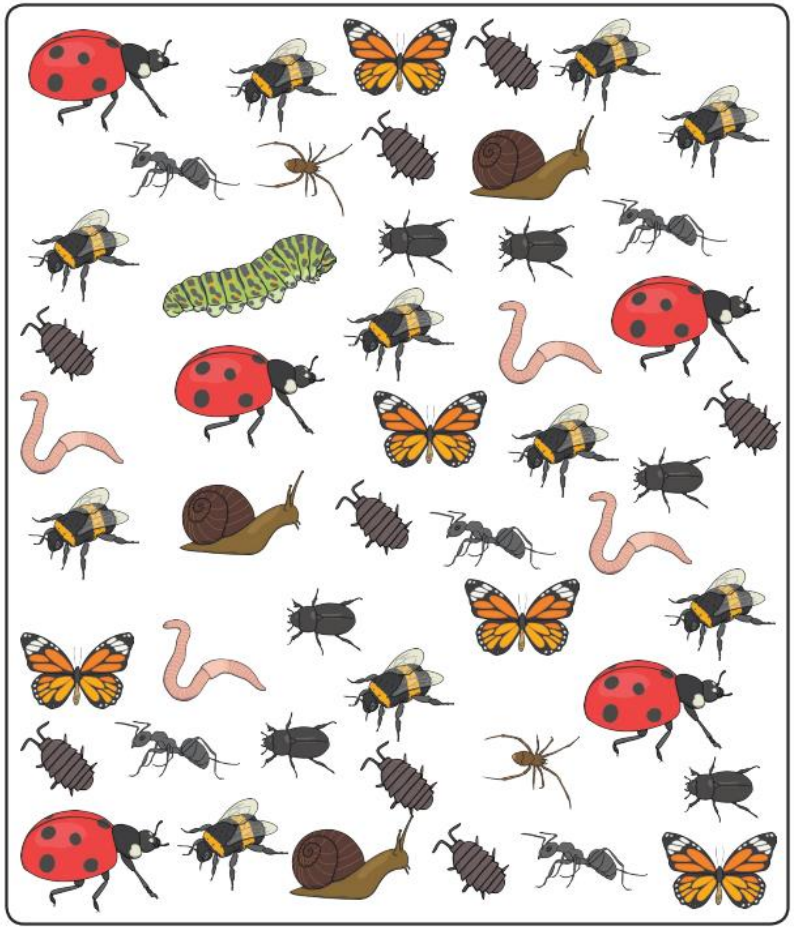

These are the minibeasts which Sallie counted in her garden.

Use the structures given to show this data in 3 different ways.

Remember to label your block graph and pictogram.

Minibeast	Tally

Green activity

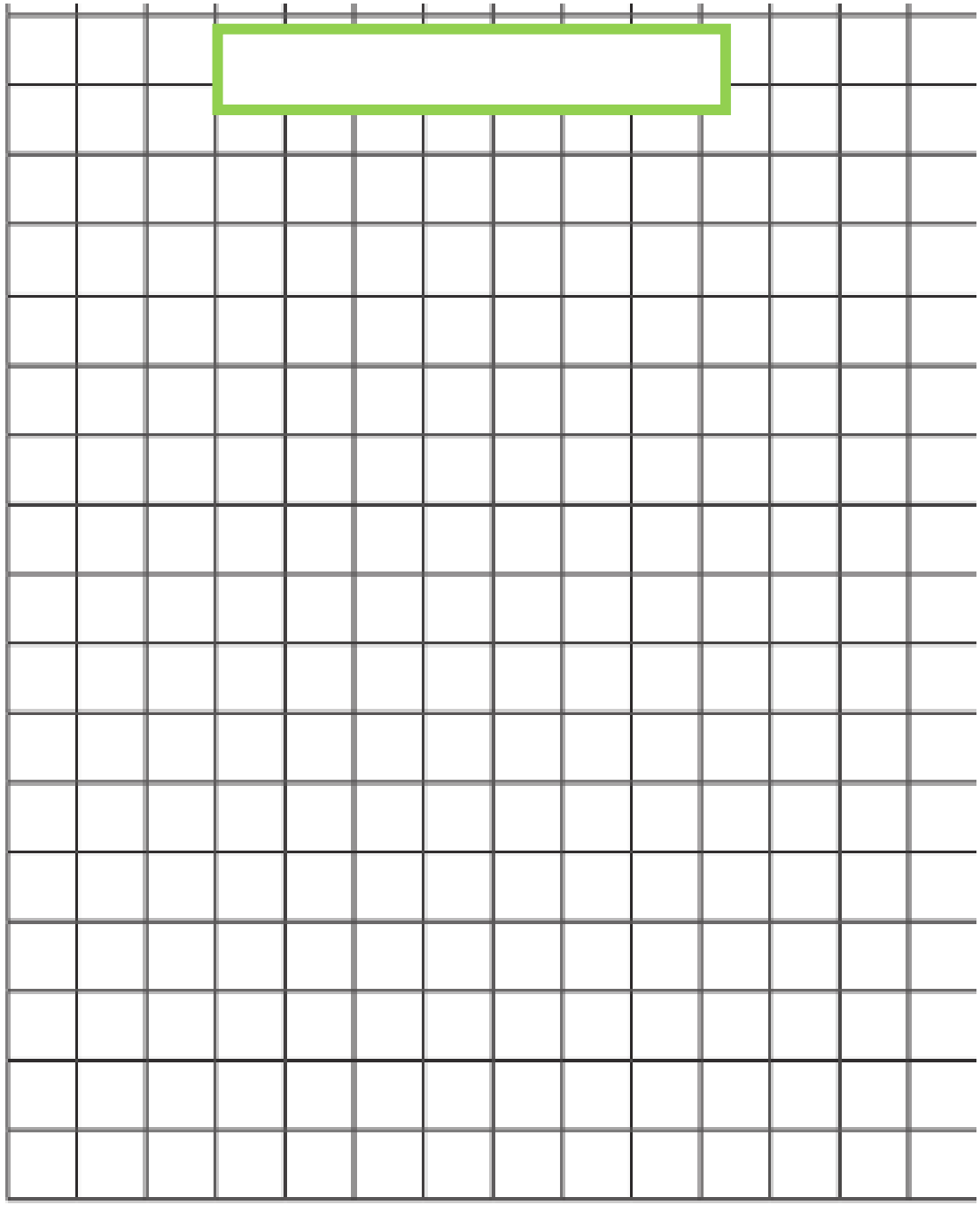

Show the data as a block graph.

Green activity

Show the data as a pictogram. You can draw the minibeasts yourself or cut them out from the pictures you counted to fill in the tally chart.

Green activity

Are any of them equal?

What is the difference between the greatest and least?

Which one is the least?

Which one is greatest?

Extra – can you answer these questions about your data.

Can you write some statements about your data?