Is It a Third?

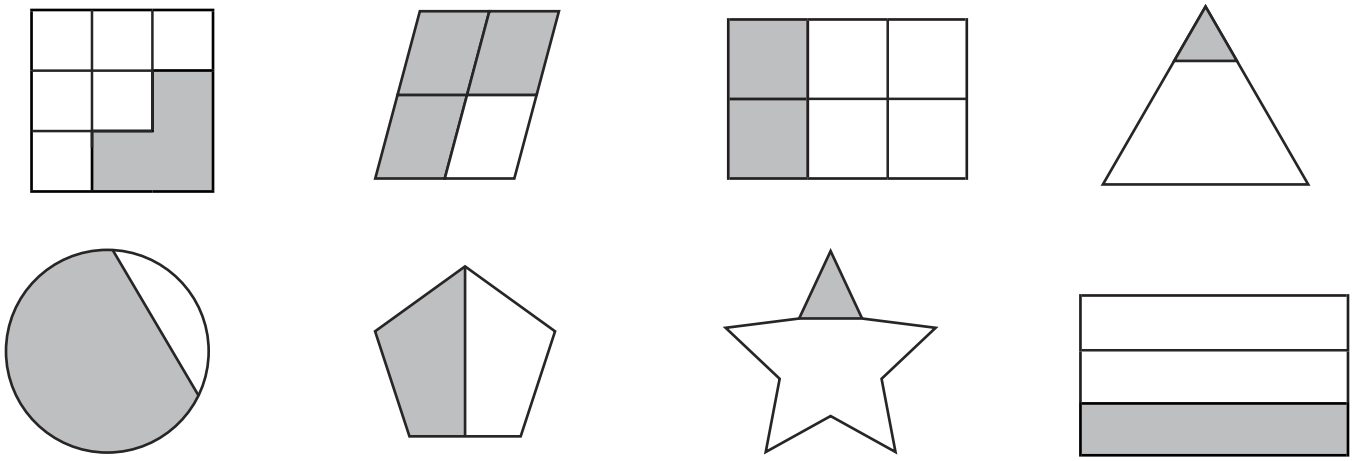

Can you sort these shapes into the correct column?

$\frac{1}{3}$	Not $\frac{1}{3}$

Is It a Third?

Can you sort these shapes into the correct column?

$\frac{1}{3}$	Not $\frac{1}{3}$
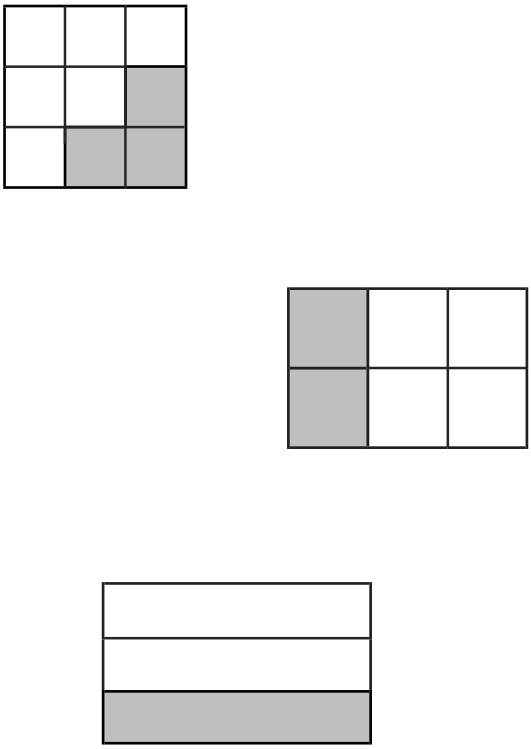	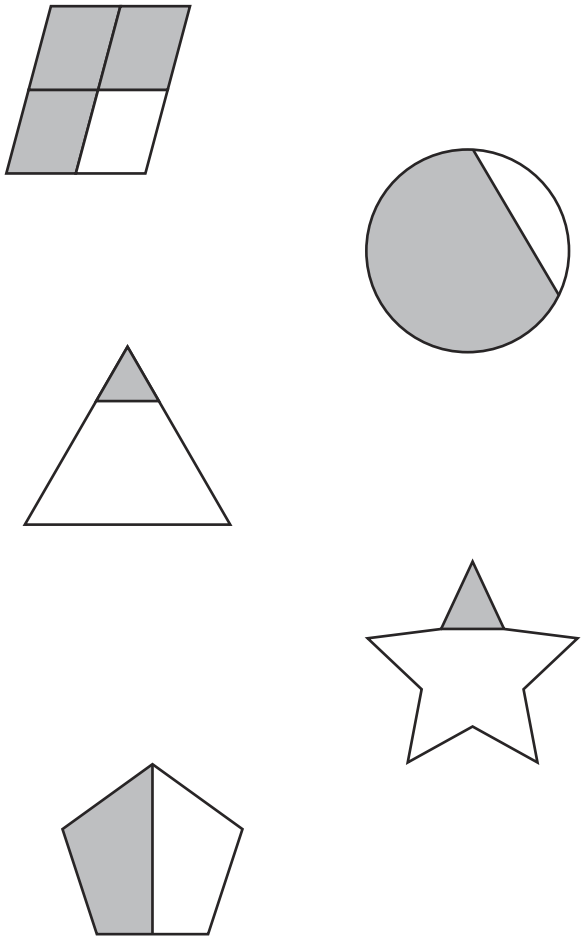