Year 3 - Perimeter

Starter – Recap of 2D shapes

Look at the 2D shapes on the next slides. Can you describe their properties using ‘sides’ and ‘vertices’?

Challenge – can you spot different lines? (Horizontal, vertical, parallel)

Square

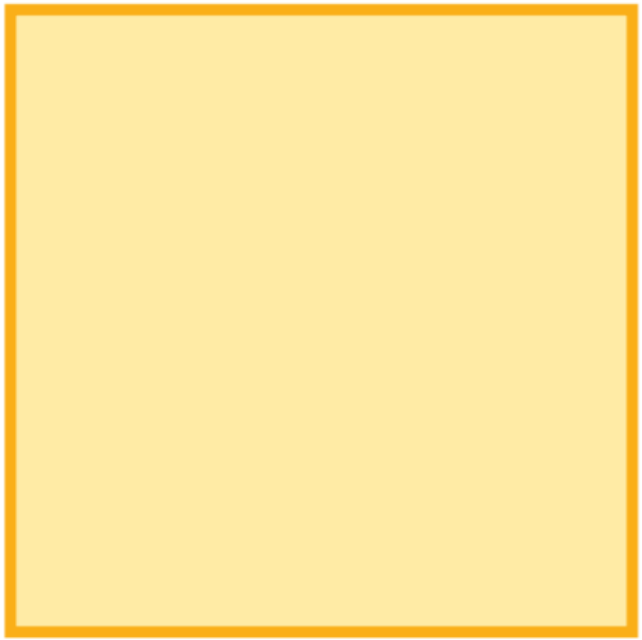

Equilateral Triangle

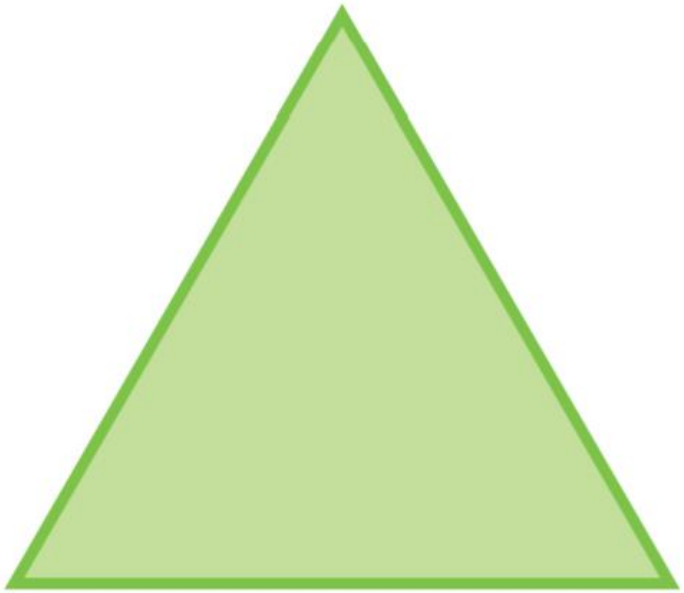

Pentagon

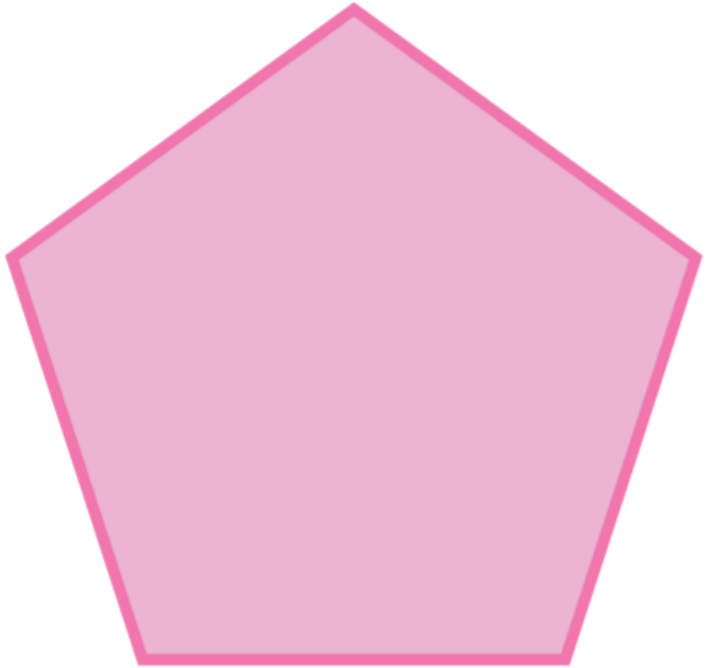

Circle

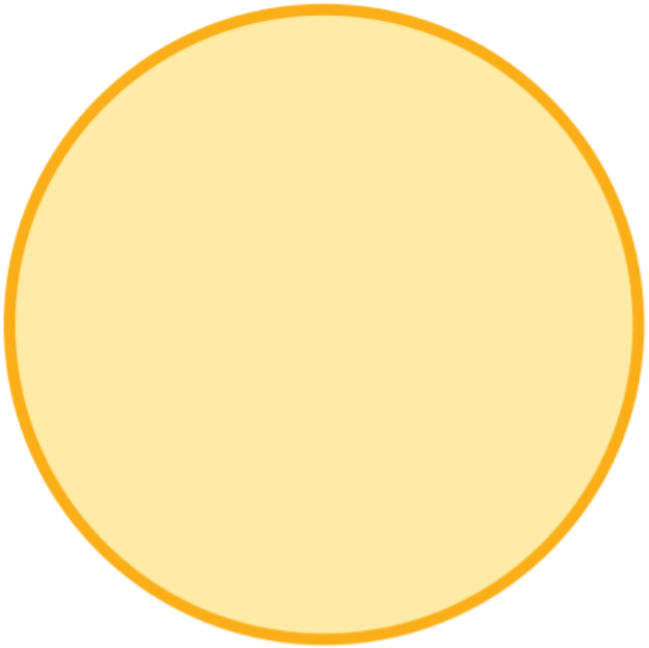

Hexagon

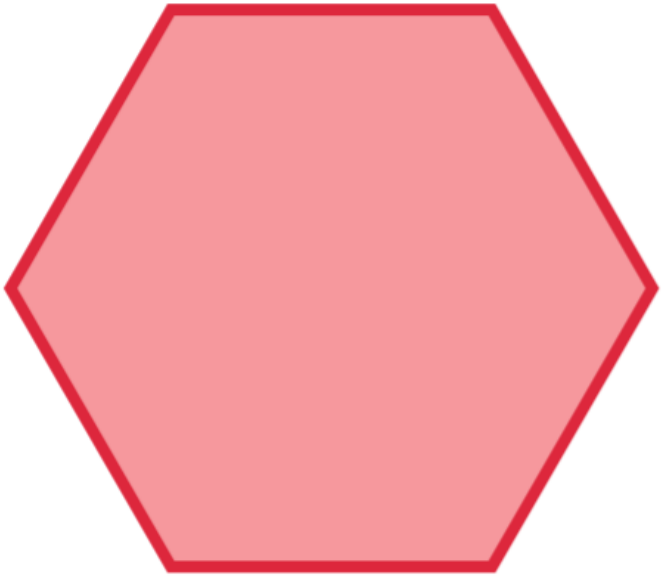

Perimeter

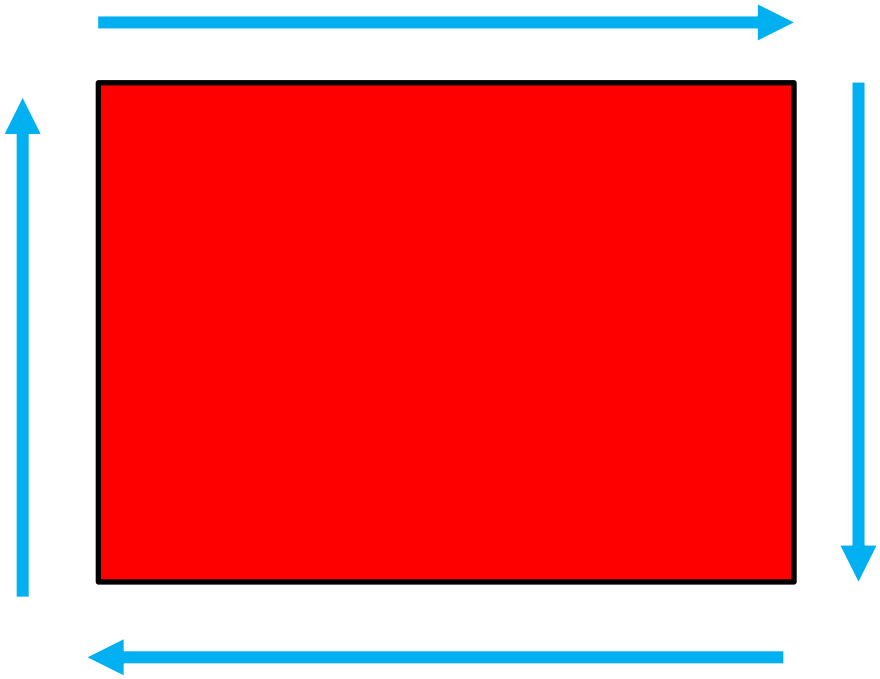

A perimeter is the measurement of the distance around a shape.

www.twinkl.co.uk
Copyright © 2010 twinkl Ltd

Polygons

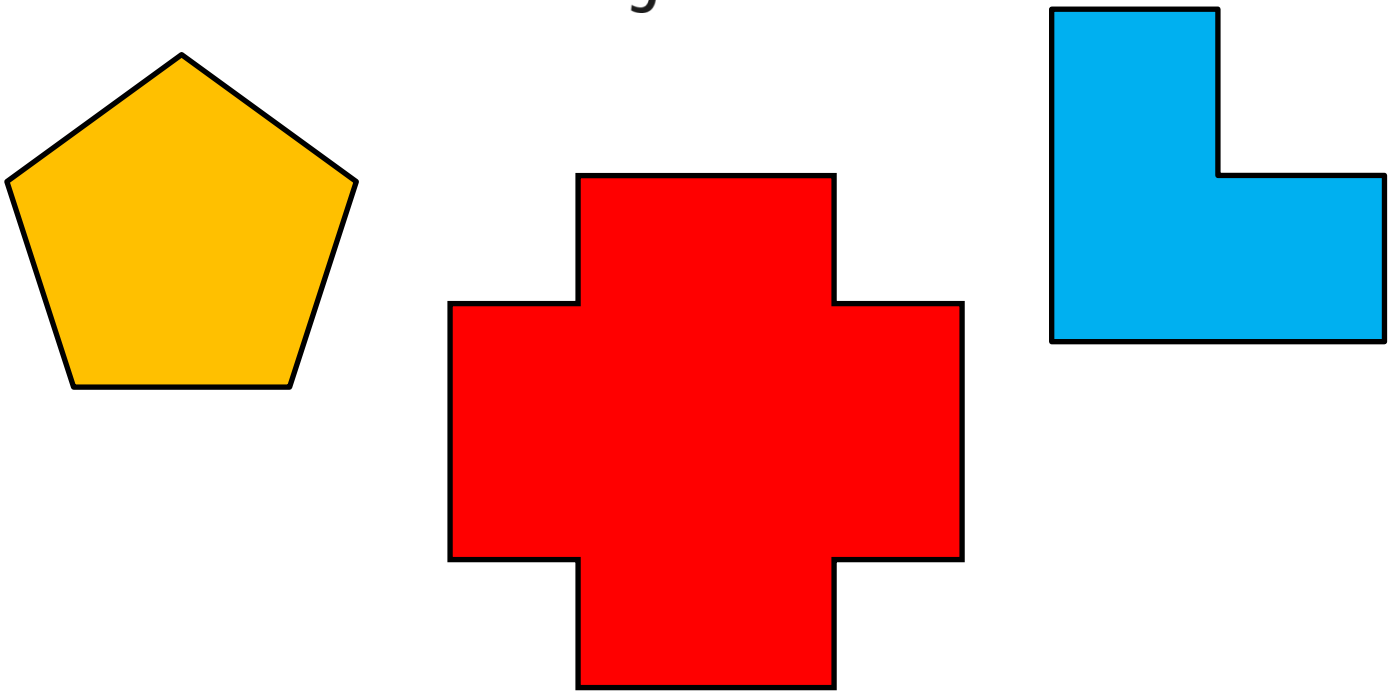

A polygon is any 2 dimensional shape that has straight sides.

www.twinkl.co.uk
Copyright © 2010 twinkl Ltd

How to Measure the Perimeter of a Rectangle

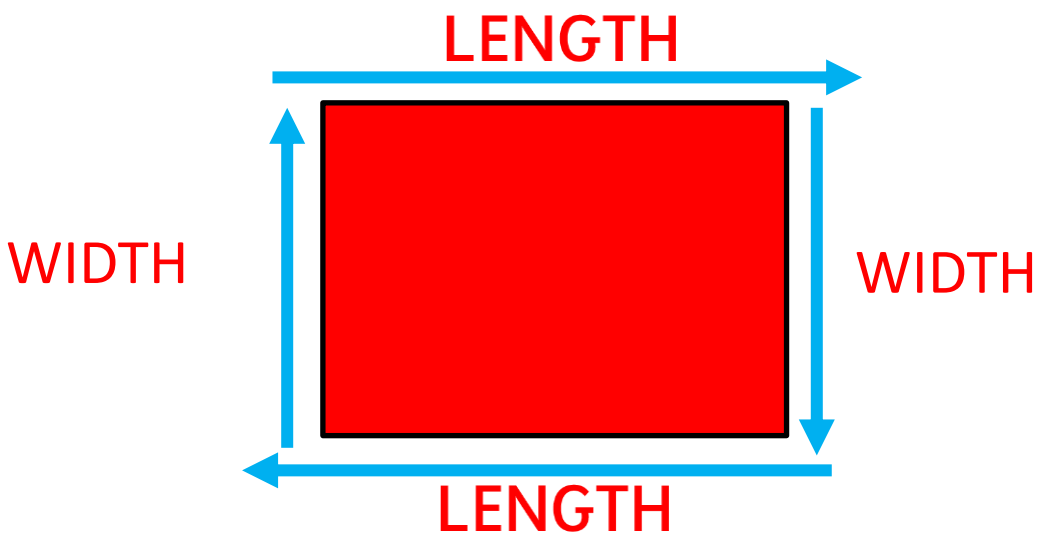

We use the length and width measurements of a rectangle to calculate the perimeter of a rectangle.

We simply add up all the length and width measurements to find the perimeter of something.

www.twinkl.co.uk
Copyright © 2010 twinkl Ltd

Another way of thinking about how to calculate the perimeter of a rectangle is:

Perimeter = 2 x LENGTH + 2 x WIDTH

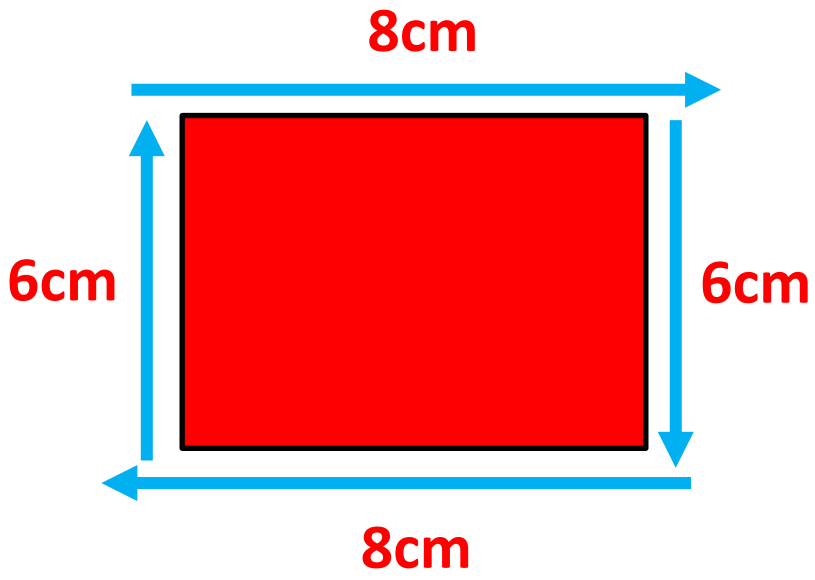

Work out the perimeter of this rectangle

www.twinkl.co.uk
Copyright © 2010 twinkl Ltd

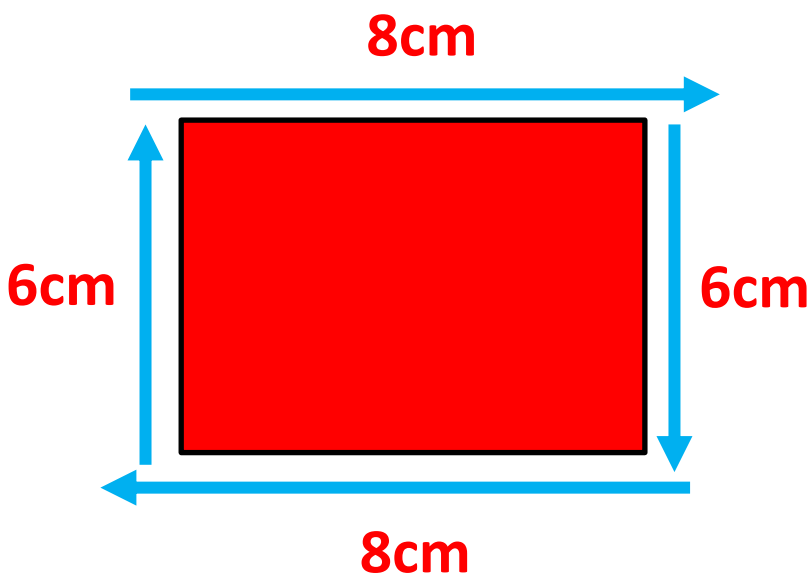

8cm + 8cm + 6cm + 6cm = 28cm

2 x 8cm + 2 x 6cm = 16cm + 12cm = 28cm

The perimeter of the rectangle is 28cm.

twinkl
www.twinkl.co.uk
Copyright © 2010 twinkl Ltd

Work out the perimeter of these shapes:

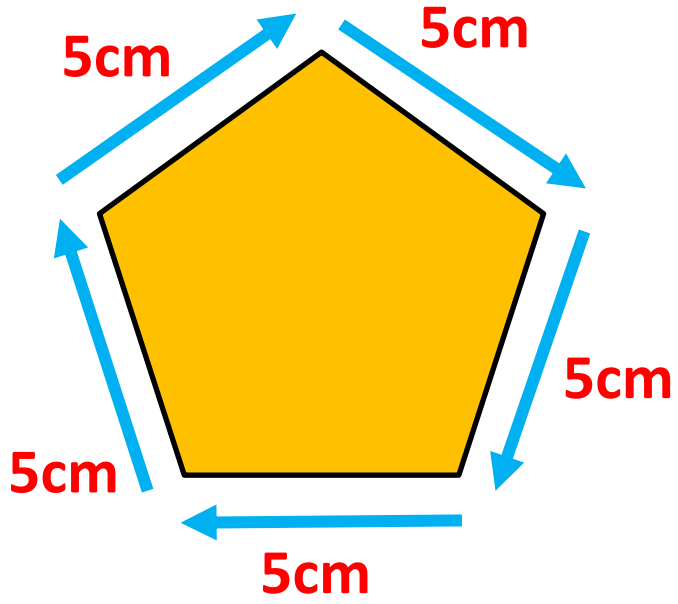

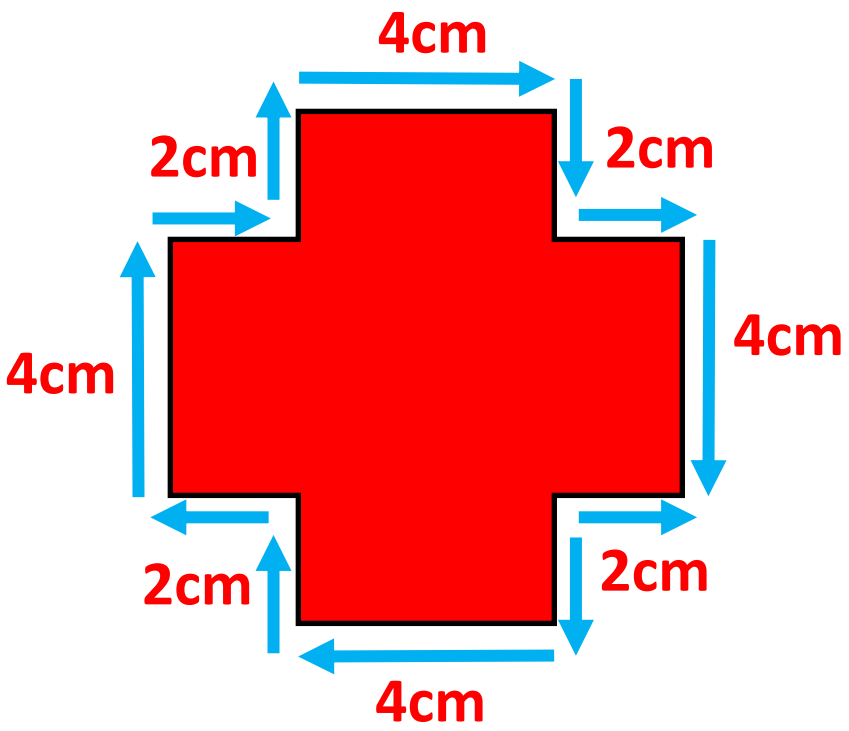

twinkl
www.twinkl.co.uk
Copyright © 2010 twinkl Ltd

Work out the perimeter of these shapes:

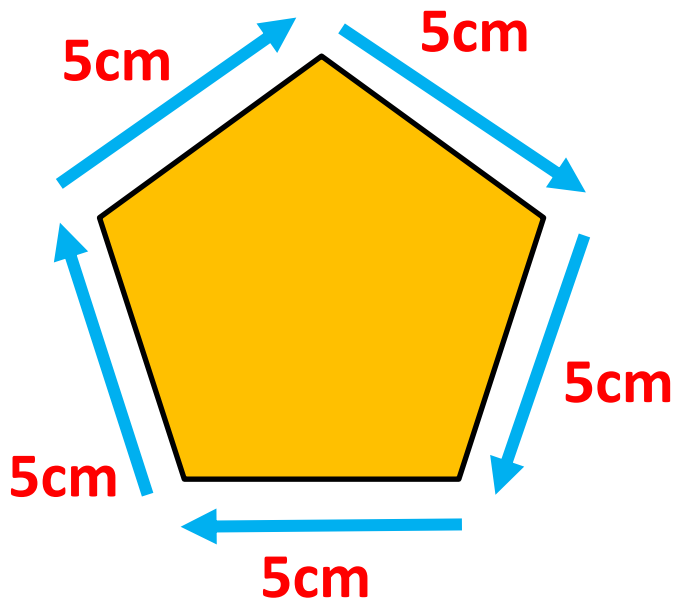

5cm + 5cm + 5cm + 5cm + 5cm = 25cm

or

5 x 5cm = 25cm

The perimeter of the pentagon is 25cm

twinkl
www.twinkl.co.uk
Copyright © 2010 twinkl Ltd

Work out the perimeter of these shapes:

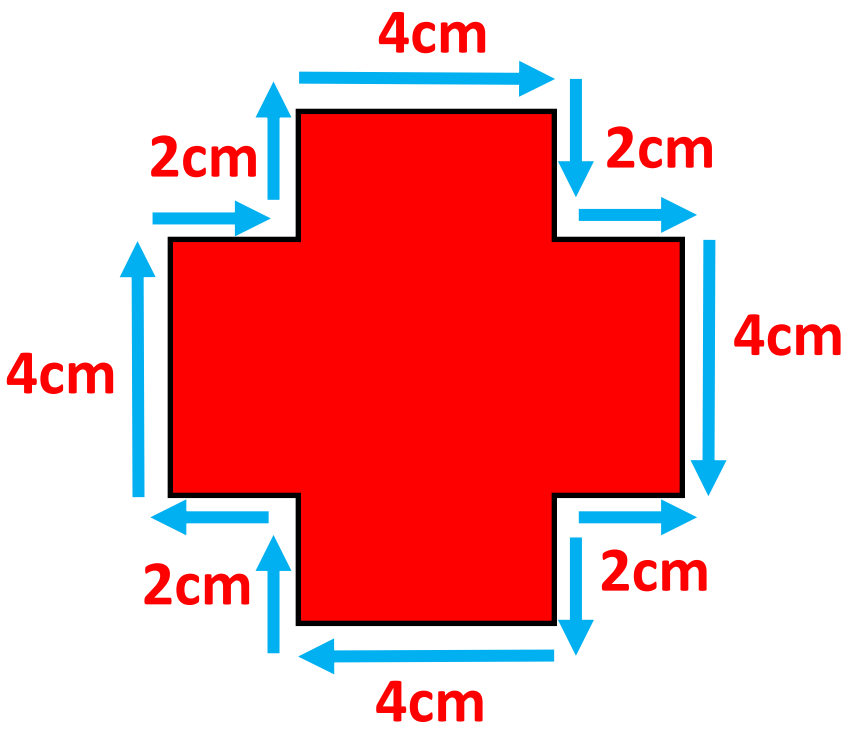

4cm + 2cm + 4cm + 2cm +
4cm + 2cm + 4cm + 2cm =
24cm

or

4 x 4cm + 4 x 2cm =
16cm + 8cm =
24cm

The perimeter of this polygon is 24cm

twinkl
www.twinkl.co.uk
Copyright © 2010 twinkl Ltd

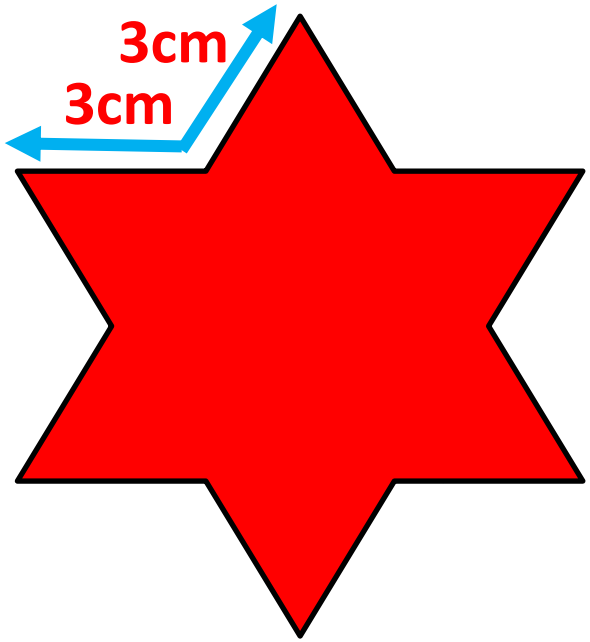

Sometimes, we don't need to measure every side of the shape, especially when the shape is symmetrical.

Work out the perimeter of this shape

twinkl
www.twinkl.co.uk
Copyright © 2010 twinkl Ltd

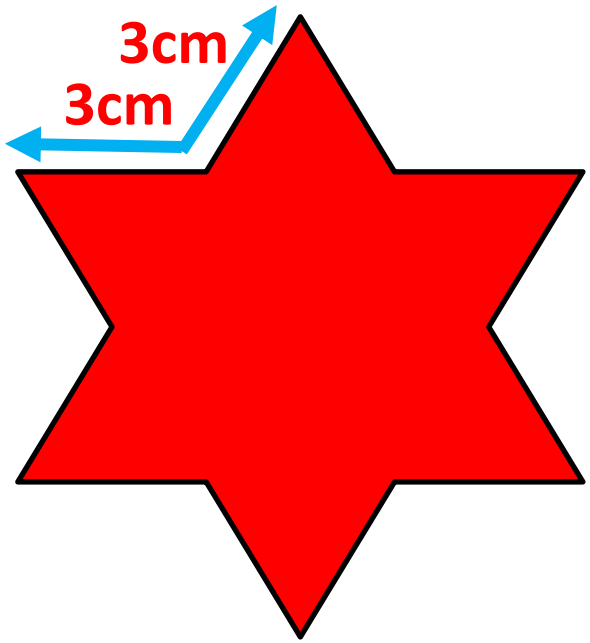

All of the sides are the same length.

There are 12 equal sides. Each side is 3cm.

3cm + 3cm + 3cm + 3cm + 3cm + 3cm + 3cm + 3cm + 3cm + 3cm + 3cm + 3cm = 36cm

or

12 x 3cm = 36cm

The perimeter is 36cm.

twinkl
www.twinkl.co.uk
Copyright © 2010 twinkl Ltd

Now select an appropriate colour challenge (blue, green or white) from the blog to complete.

Good luck!

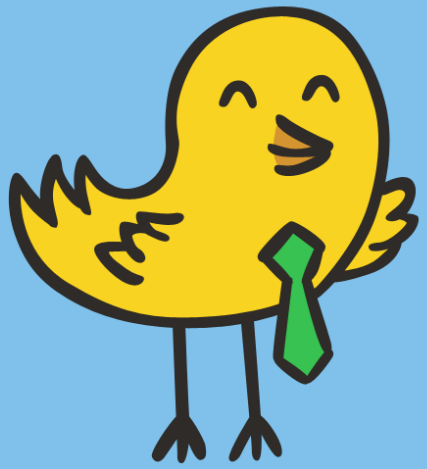

THE END

www.twinkl.co.uk
Copyright © 2010 twinkl Ltd